Name: _____

Fact Family Arrays

Write a fact family shown by each array.

example

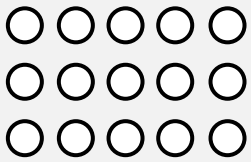

3 X 5 = 15

5 X 3 = 15

15 ÷ 3 = 5

15 ÷ 5 = 3

a.

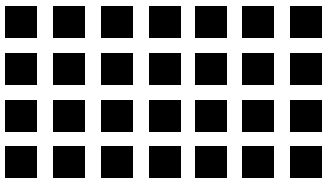

_____

_____

_____

_____

b.

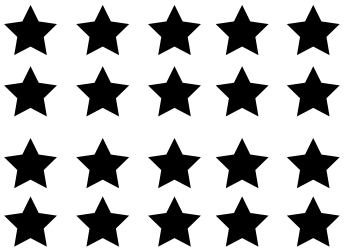

_____

_____

_____

_____

c.

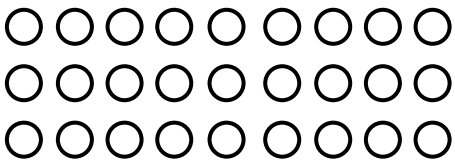

_____

_____

_____

_____

d.

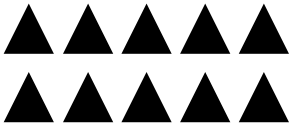

_____

_____

_____

_____

e.

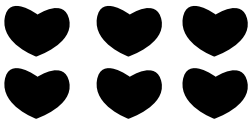

_____

_____

_____

_____

f.

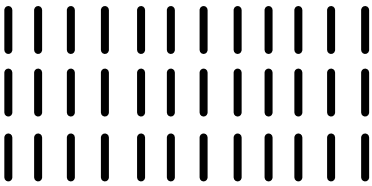

_____

_____

_____

_____

g.

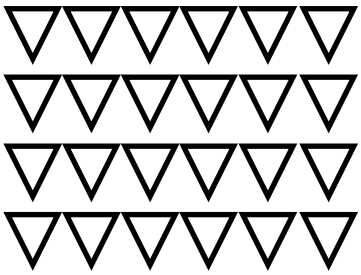

_____

_____

_____

_____

h.

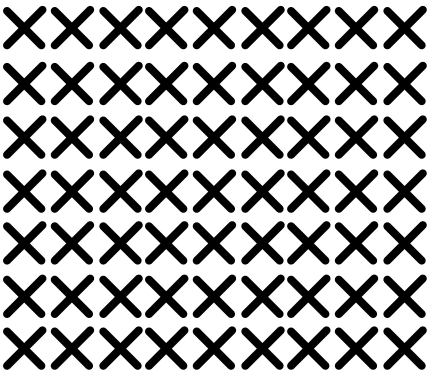

_____

_____

_____

_____