Name: _____

Farm Perimeter

Use a ruler to answer the questions below.

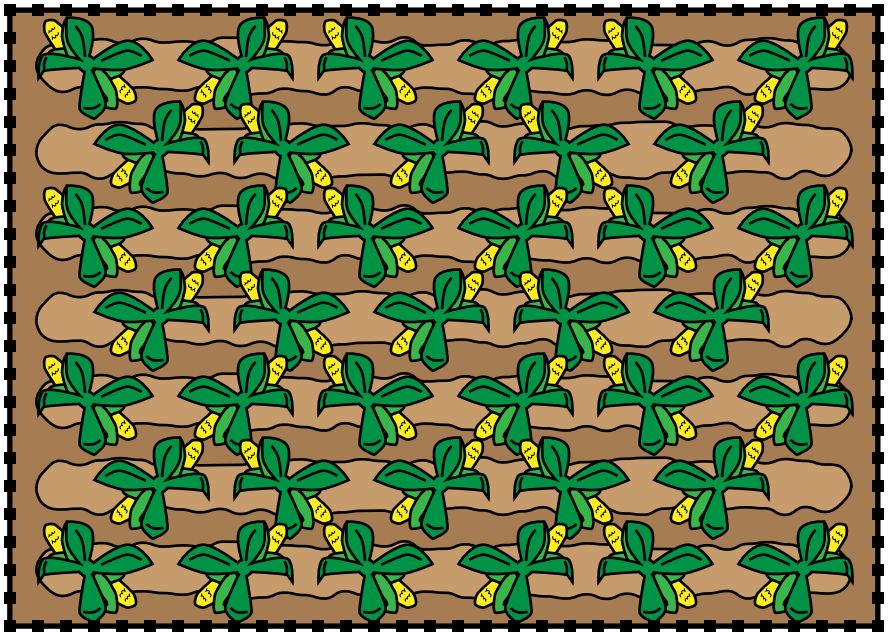

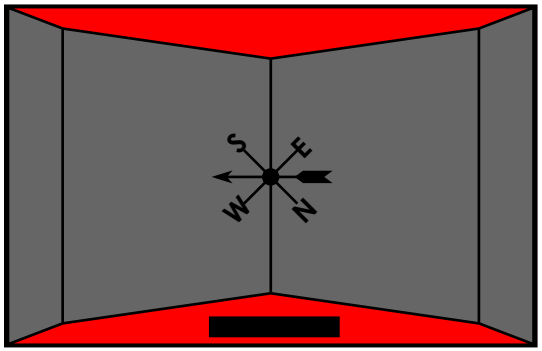

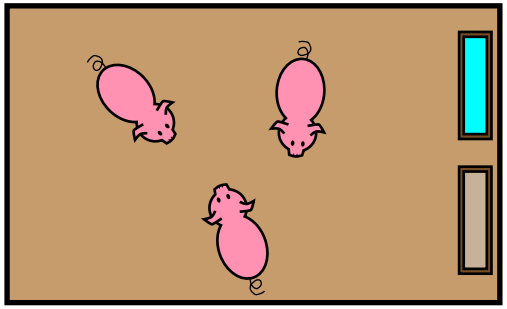

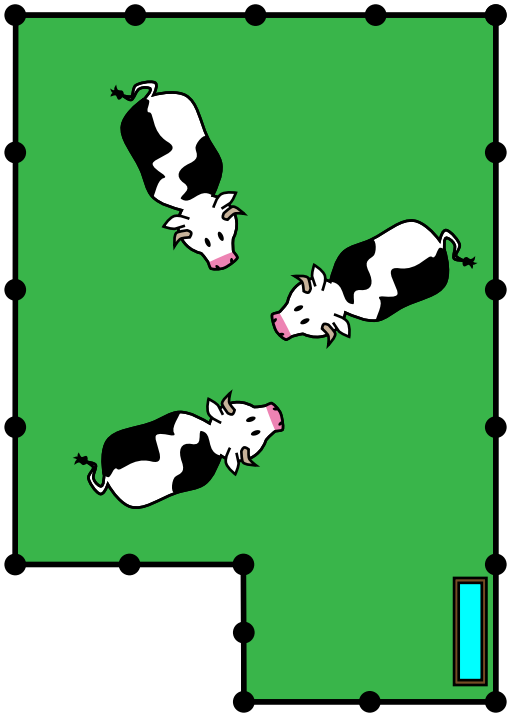

1. Measure the lengths of the sides of the corn field in centimeters. Label the lengths on the picture above.

What is the perimeter of the corn field? _____

2. Measure the lengths of the sides of the pigs' pen in centimeters. Label the lengths on the picture above.

What is the perimeter of the pigs' pen? _____

3. Measure the lengths of the sides of the cows' field in centimeters. Label the lengths on the picture above.

What is the perimeter of the cows' field? _____