Day 1

Watch the **Day 1 Lesson**
hand2mind-link.com/M1W8D1

Circle the correct answer for each question.

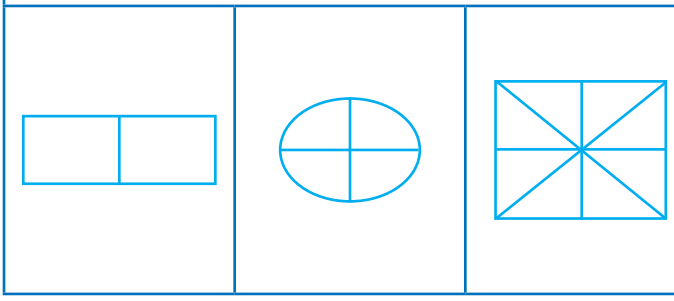

Which shape is divided into halves?

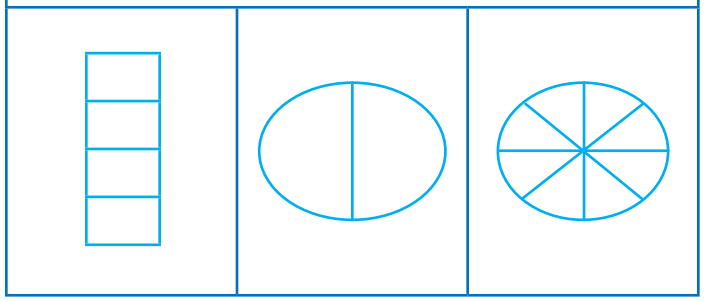

Which shape is divided into fourths?

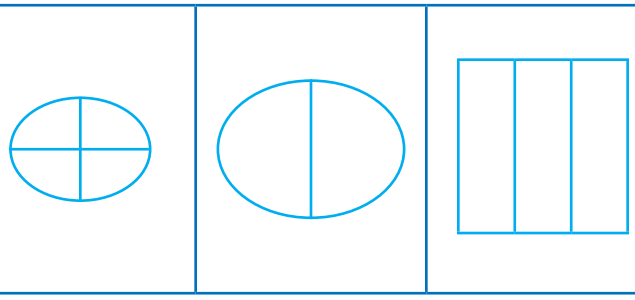

Which shape is divided into halves?

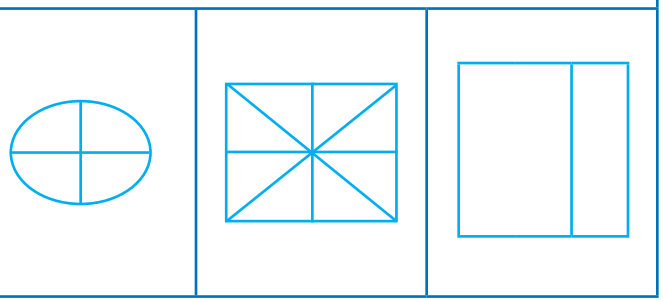

Which shape is divided into fourths?

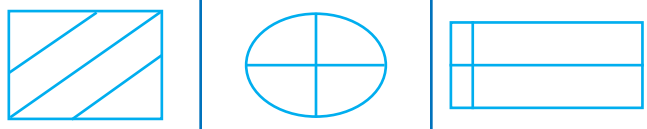

Which shape is divided into **equal** fourths?

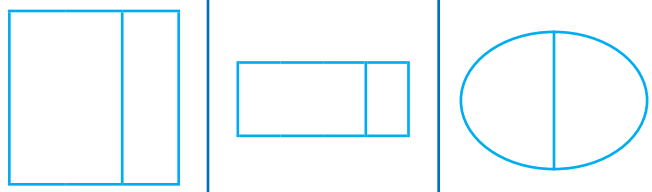

Which shape is divided into **equal** halves?

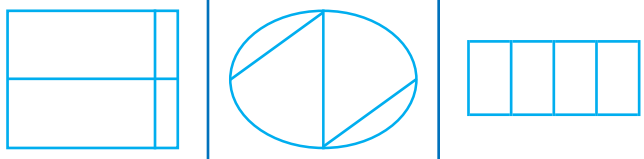

Which shape is divided into **equal** fourths?

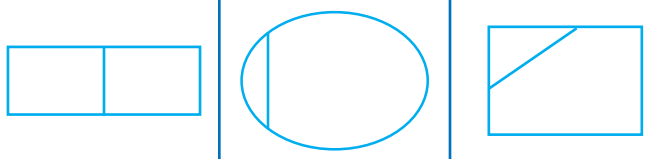

Which shape is divided into **equal** halves?

Day 1 (continued)

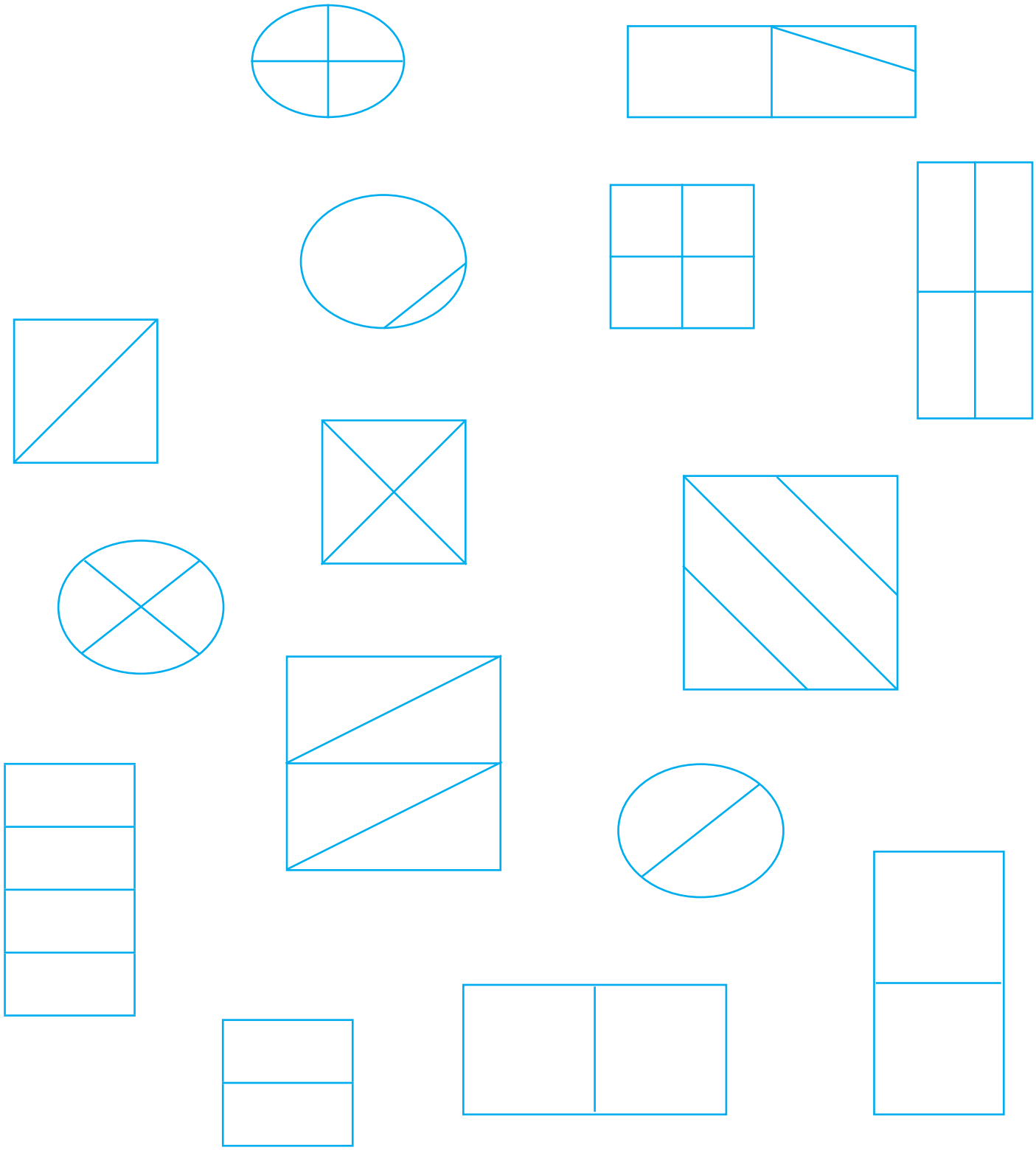

Draw a circle around each image that is divided into halves.
Draw a square around each image that is divided into fourths.