17

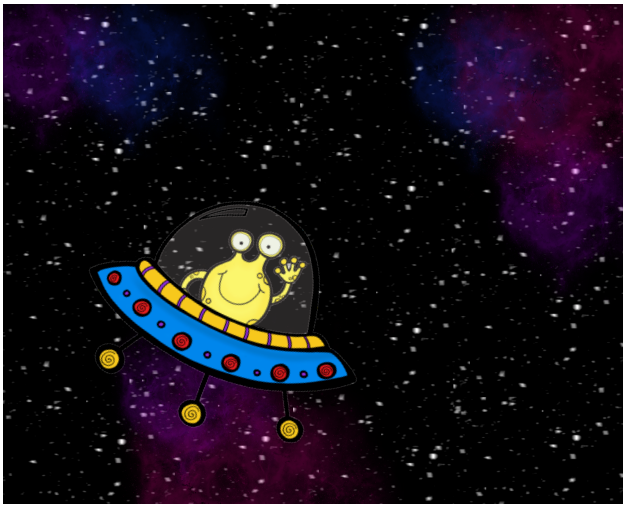

96 - ☐ = 34

18

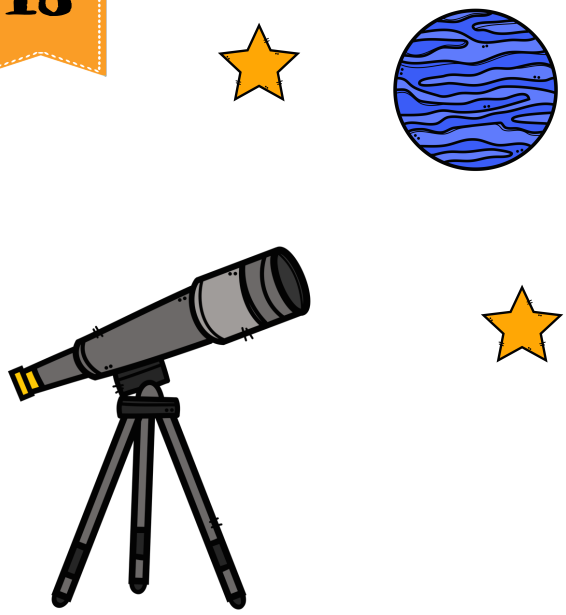

87 - ☐ = 72

19

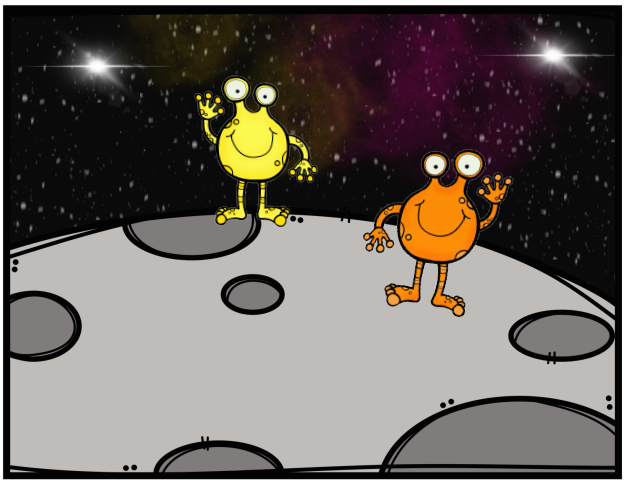

65 - ☐ = 42

20

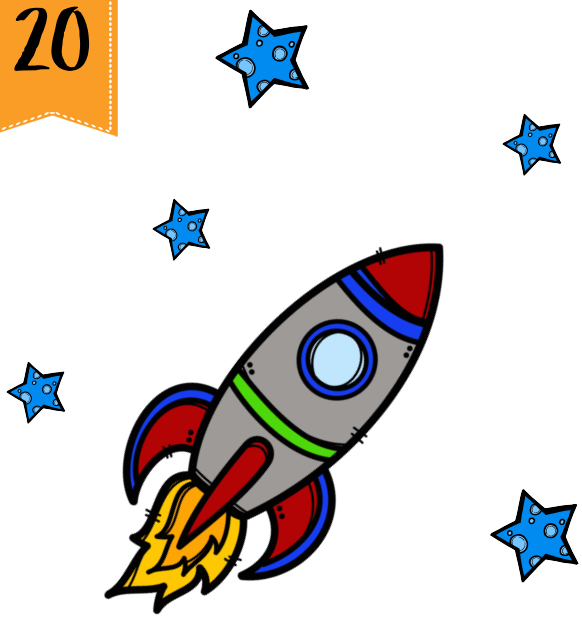

89 - ☐ = 53