21

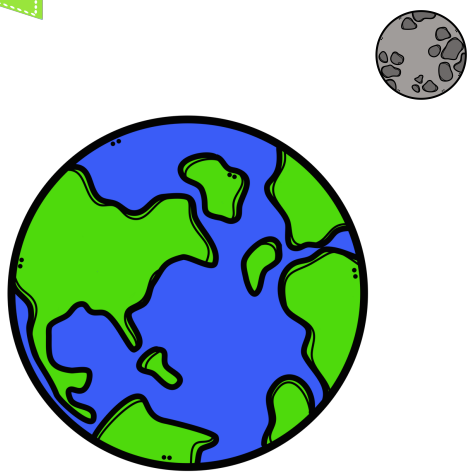

32 - ☐ = 7

22

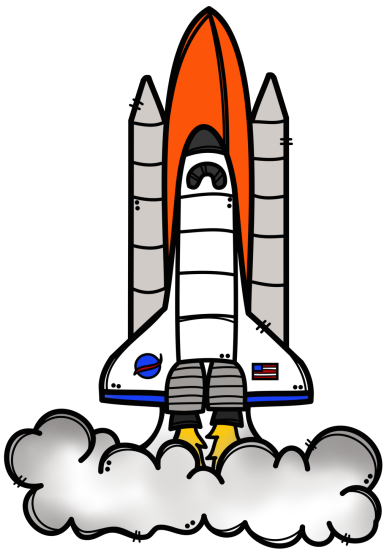

49 - ☐ = 14

23

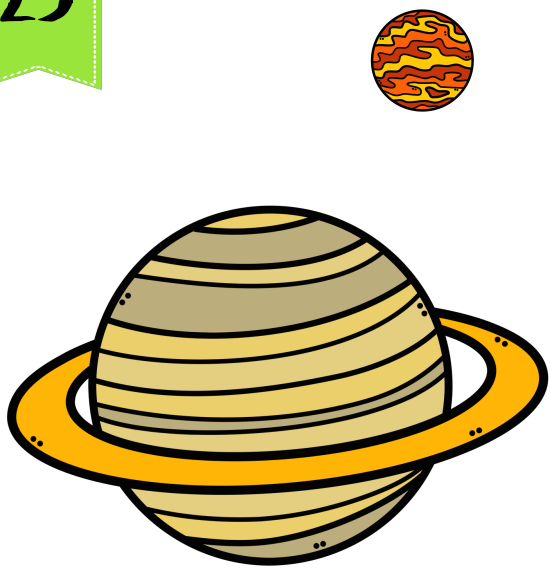

70 - ☐ = 18

24

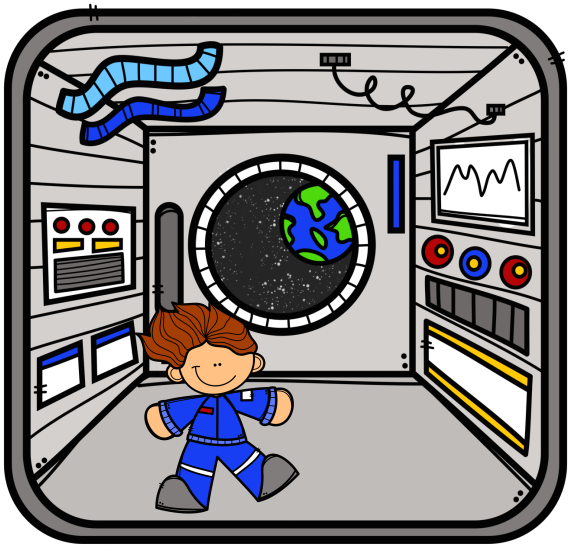

26 - ☐ = 9