29

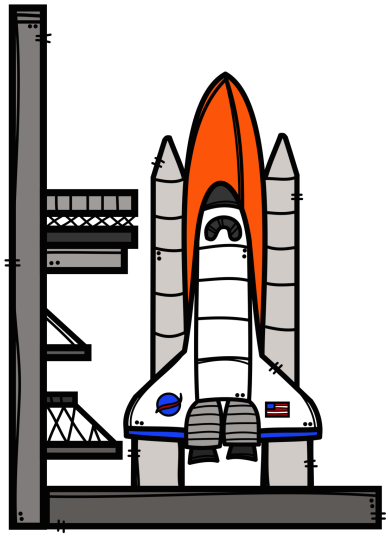

99 - ☐ = 24

30

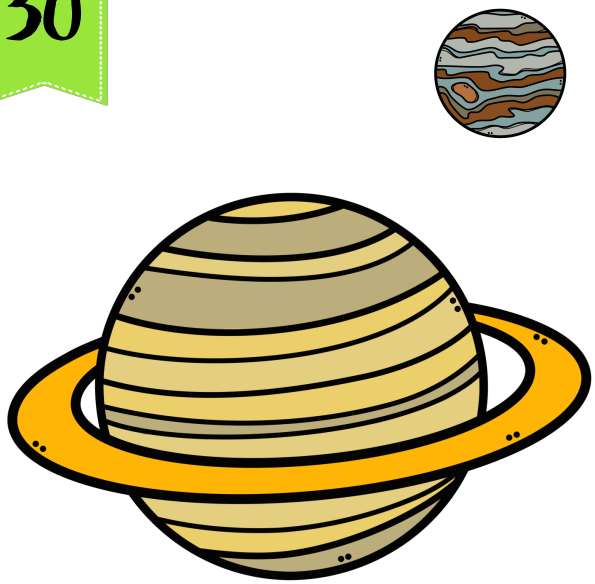

97 - ☐ = 56

31

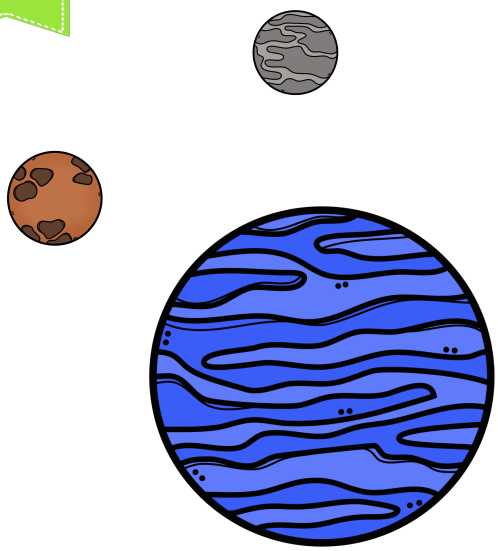

35 - ☐ = 15

32

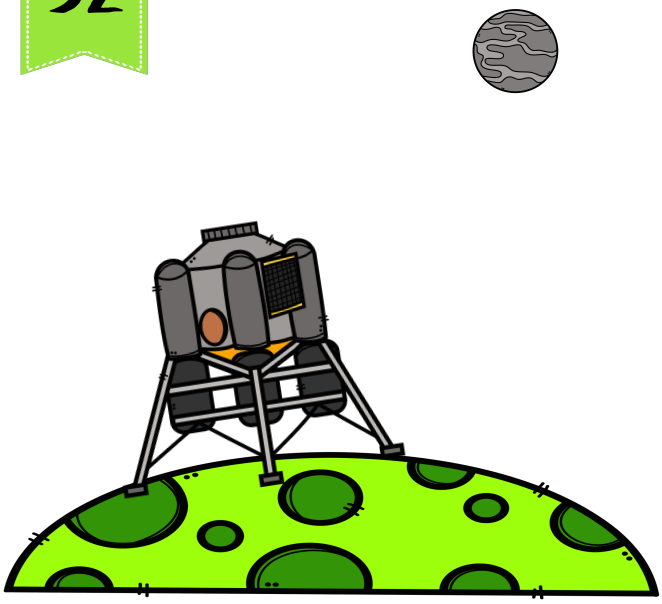

88 - ☐ = 65

33

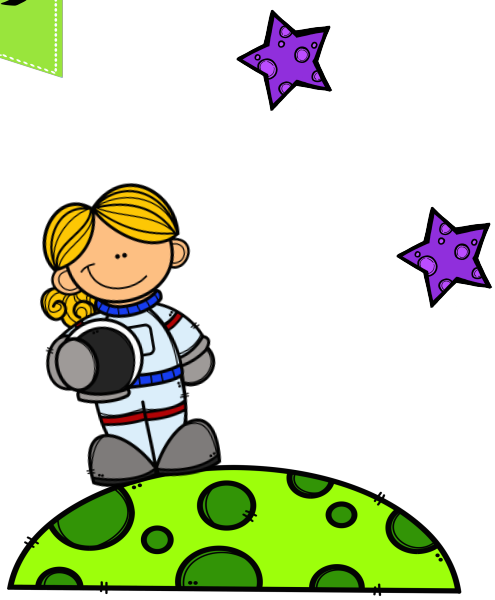

64 - ☐ = 13

34

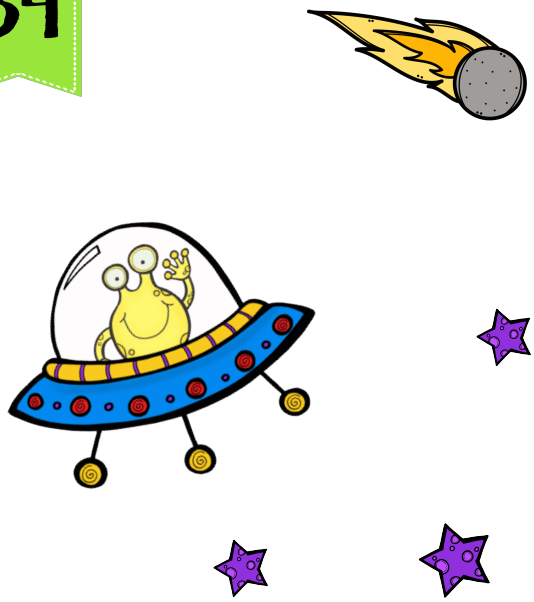

53 - ☐ = 24

35

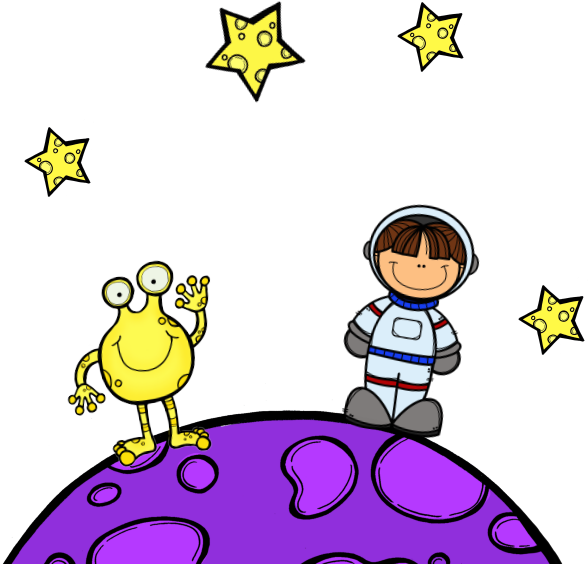

58 - ☐ = 17

36

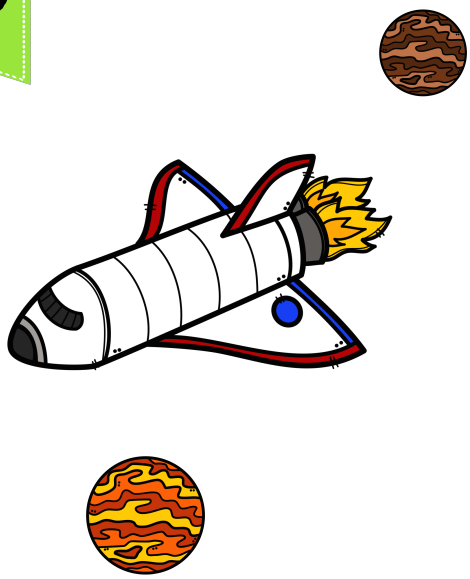

79 - ☐ = 28