Name_____ Date_____

Multiplication Practice

Write a number sentence for each array.

1.

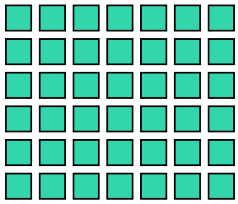

_____

2.

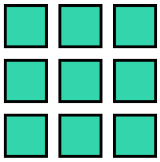

_____

3.

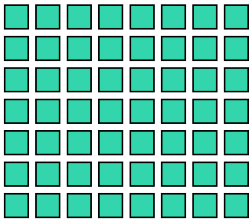

_____

4.

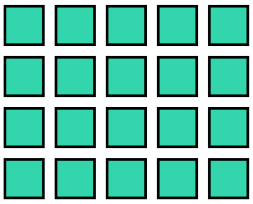

_____

5.

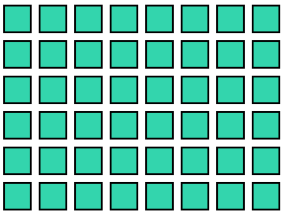

_____

6.

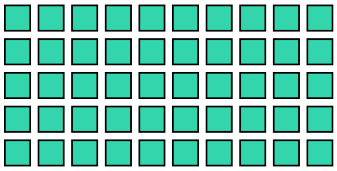

_____

7.

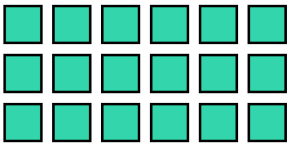

_____

8.

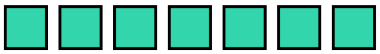

_____

9.

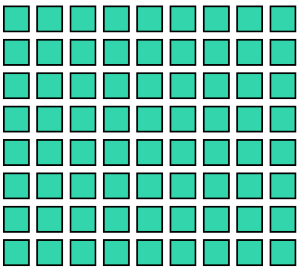

_____

10.

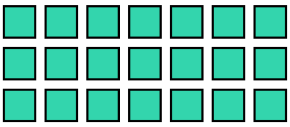

_____

11.

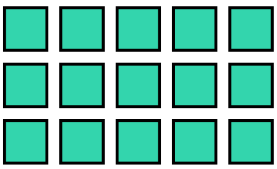

_____

12.

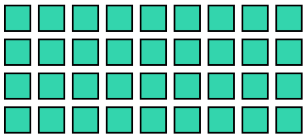

_____

©2016 All About Elementary

Name_____ Date_____

Multiplication Practice

Write a number sentence for each array.

1.

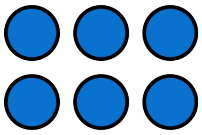

_____

2.

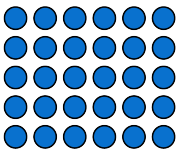

_____

3.

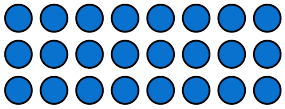

_____

4.

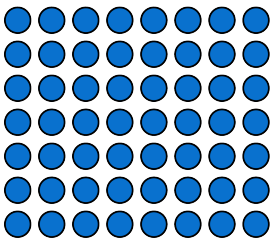

_____

5.

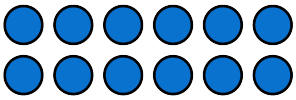

_____

6.

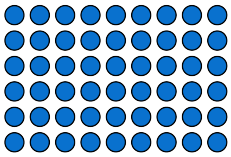

_____

7.

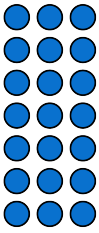

_____

8.

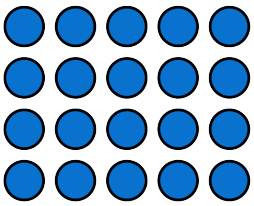

_____

9.

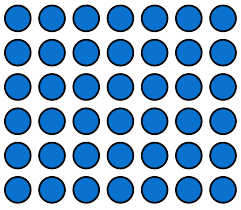

_____

10.

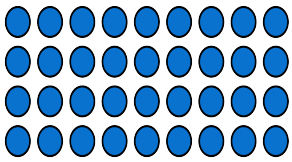

_____

11.

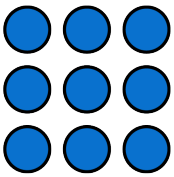

_____

12.

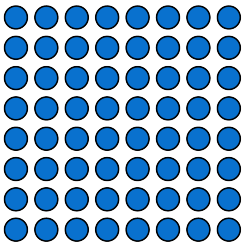

_____

©2016 All About Elementary